





Paddington shopper gaver


1


Hjelp Paddington med å regne ut hva gavene koster til sammen. Skriv opp regnestykkene i ruteboken slik:


$$\begin{array}{r} 1 \\ 27 \\ + 9 \\ \hline = 36 \\ \hline \hline \end{array}$$





 = kr




 = kr



 = kr



 = kr





Paddington shopper gaver


2


Hjelp Paddington med å regne ut hva gavene koster til sammen. Skriv opp regnestykkene i ruteboken slik:


$$\begin{array}{r} 1 \\ 27 \\ + 9 \\ \hline = 36 \\ \hline \hline \end{array}$$





 = kr




 = kr



 = kr



 = kr