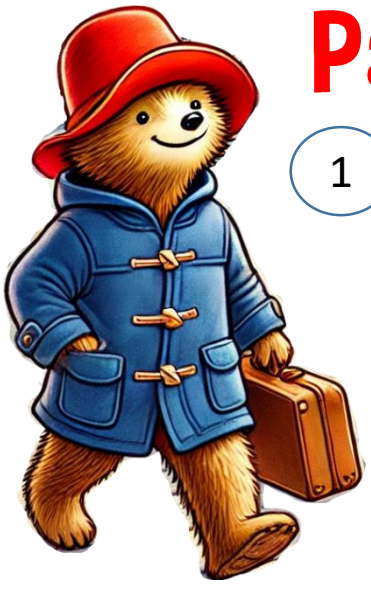

Paddington shopper gaver

1

Hjelp Paddington med å regne ut hva gavene koster til sammen. Skriv opp regnestykkene i ruteboken slik:

1
27
+ 9
= 36

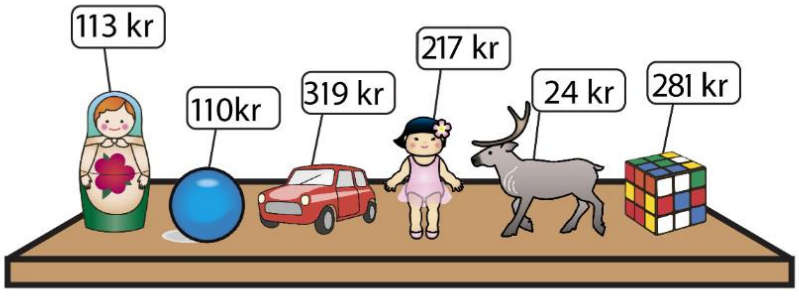

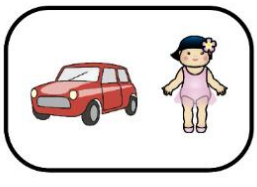

= ☐ kr

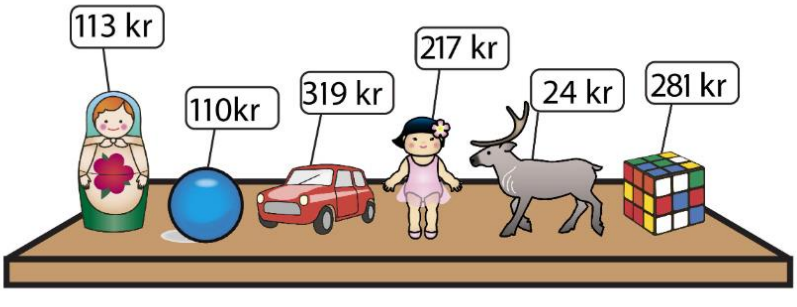

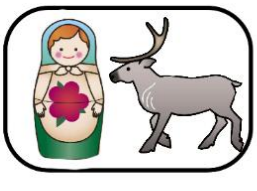

= ☐ kr

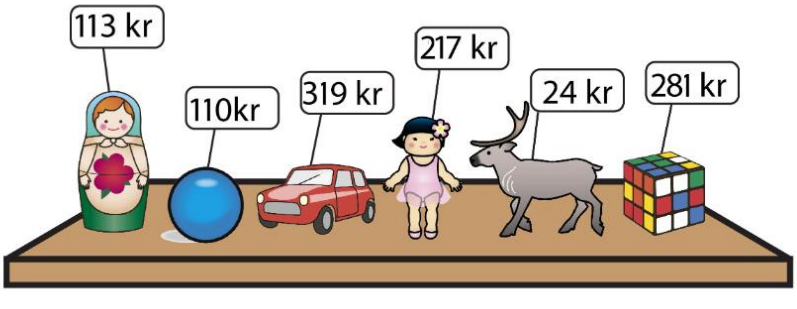

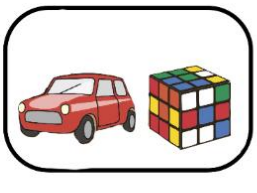

= ☐ kr

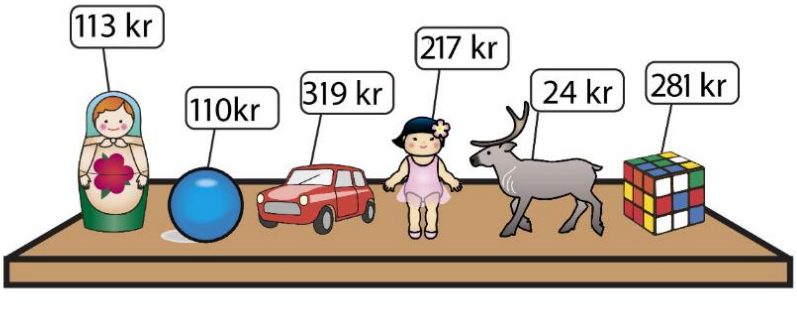

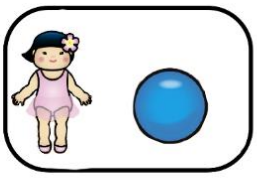

= ☐ kr

Hvor mange penger har han brukt til sammen på alle gavene? ☐