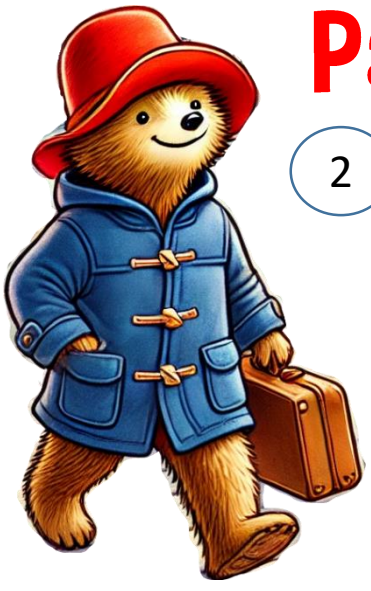

Paddington shopper gaver

2

Hjelp Paddington med å regne ut hva gavene koster til sammen. Skriv opp regnestykkene i ruteboken slik:

$$\begin{array}{r} {\scriptstyle 1} \\ 27 \\ +\ 9 \\ \hline = 36 \\ \hline\hline \end{array}$$

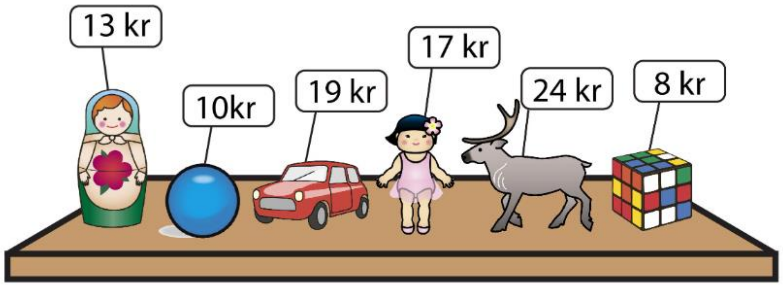

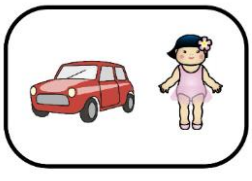 = ☐ kr

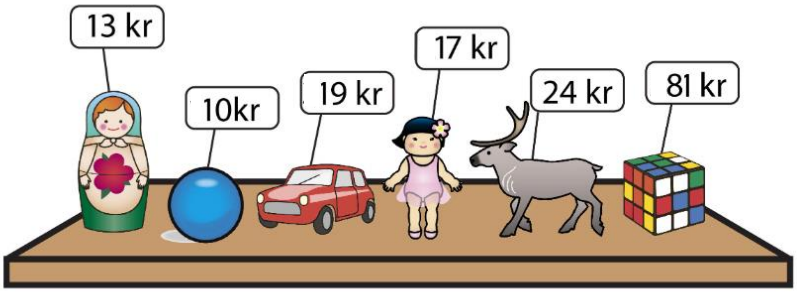

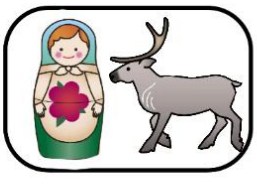 = ☐ kr

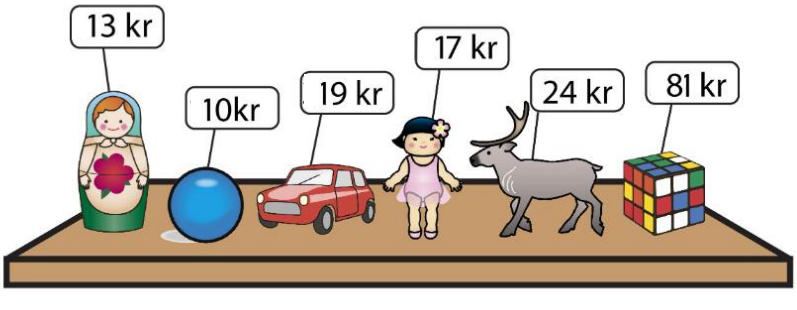

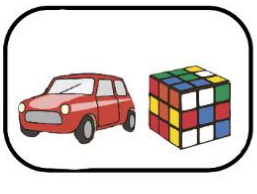 = ☐ kr

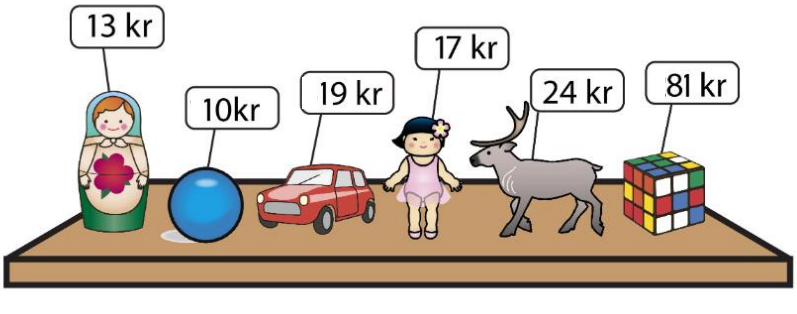

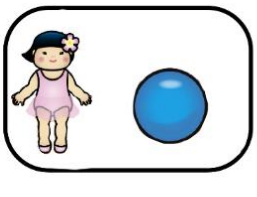 = ☐ kr